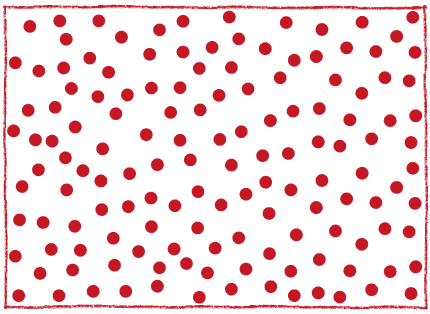

Wie viele Punkte sind es ungefähr? Schätze.
Lege dann mit den Punktekarten aus.

Geschätzt:

Gelegt:

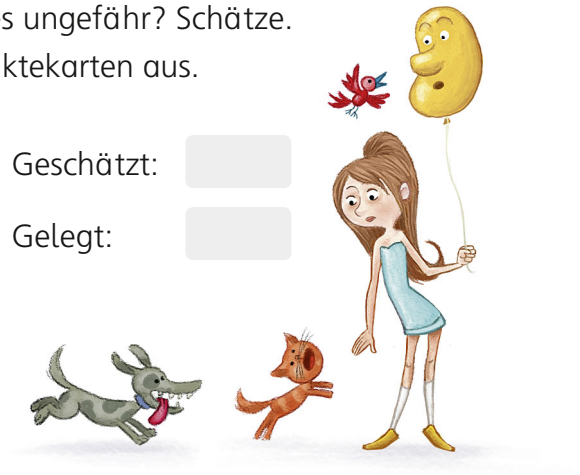

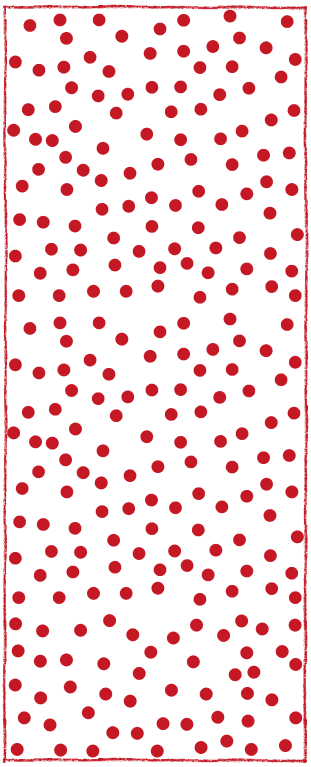

Geschätzt:

Gelegt:

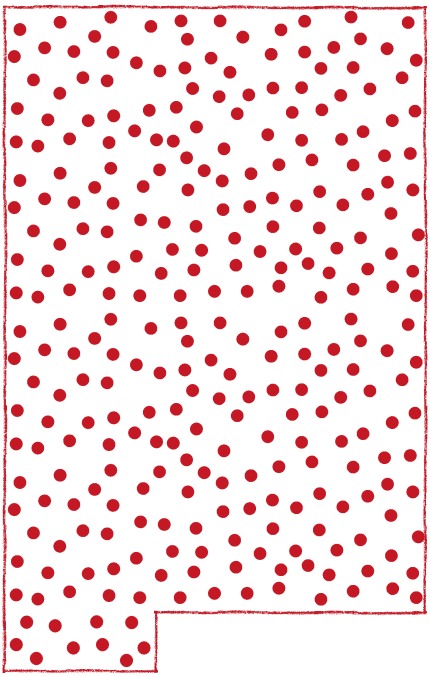

Geschätzt:

Gelegt:

001-033_FH_3.indd 8 25.11.2011 11:08:11 Uhr

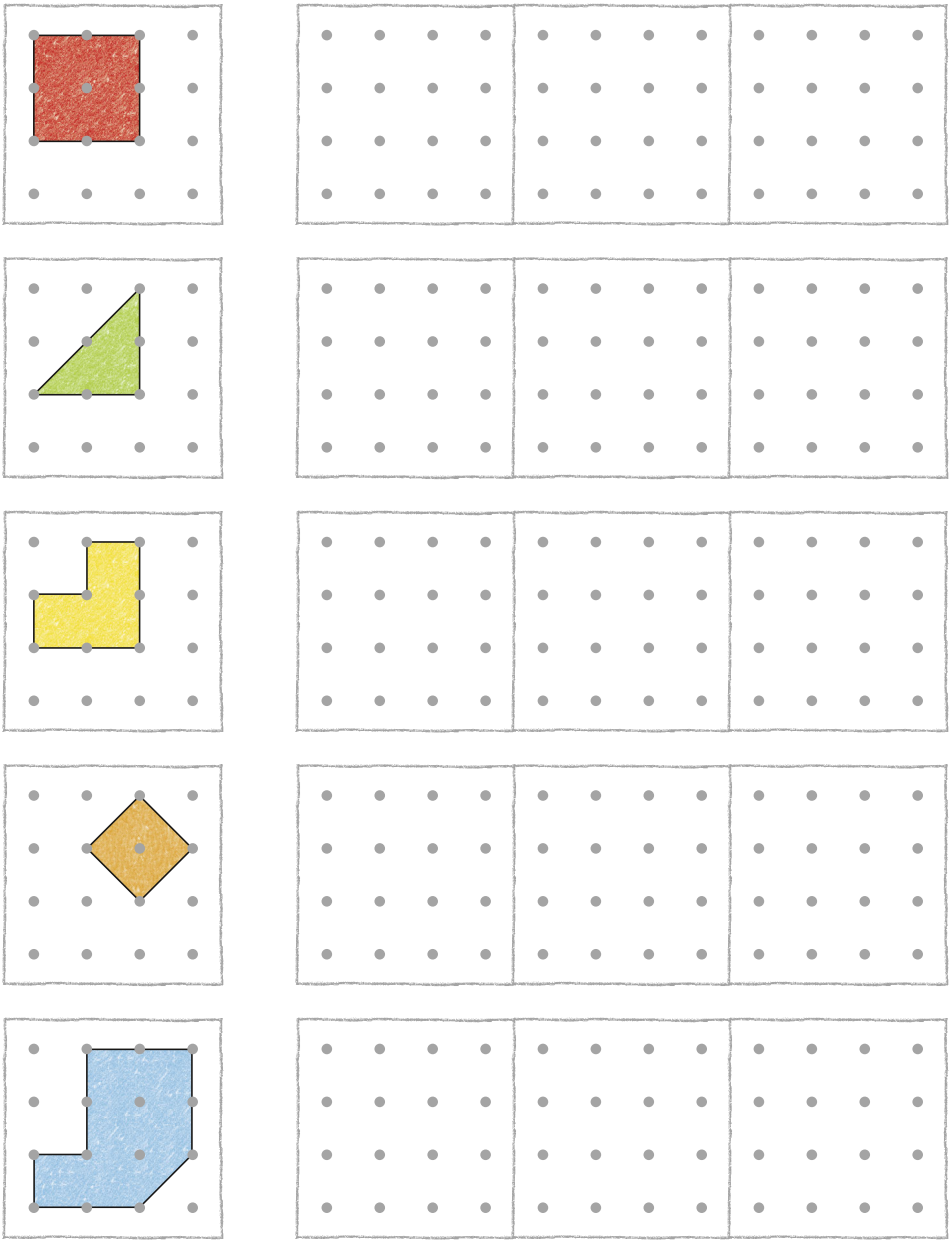

Finde zu jeder vorgegebenen Figur drei weitere Figuren, die eine gleich große Fläche haben. Zeichne sie ein.

001-033_FH_3.indd 9 25.11.2011 11:09:55 Uhr

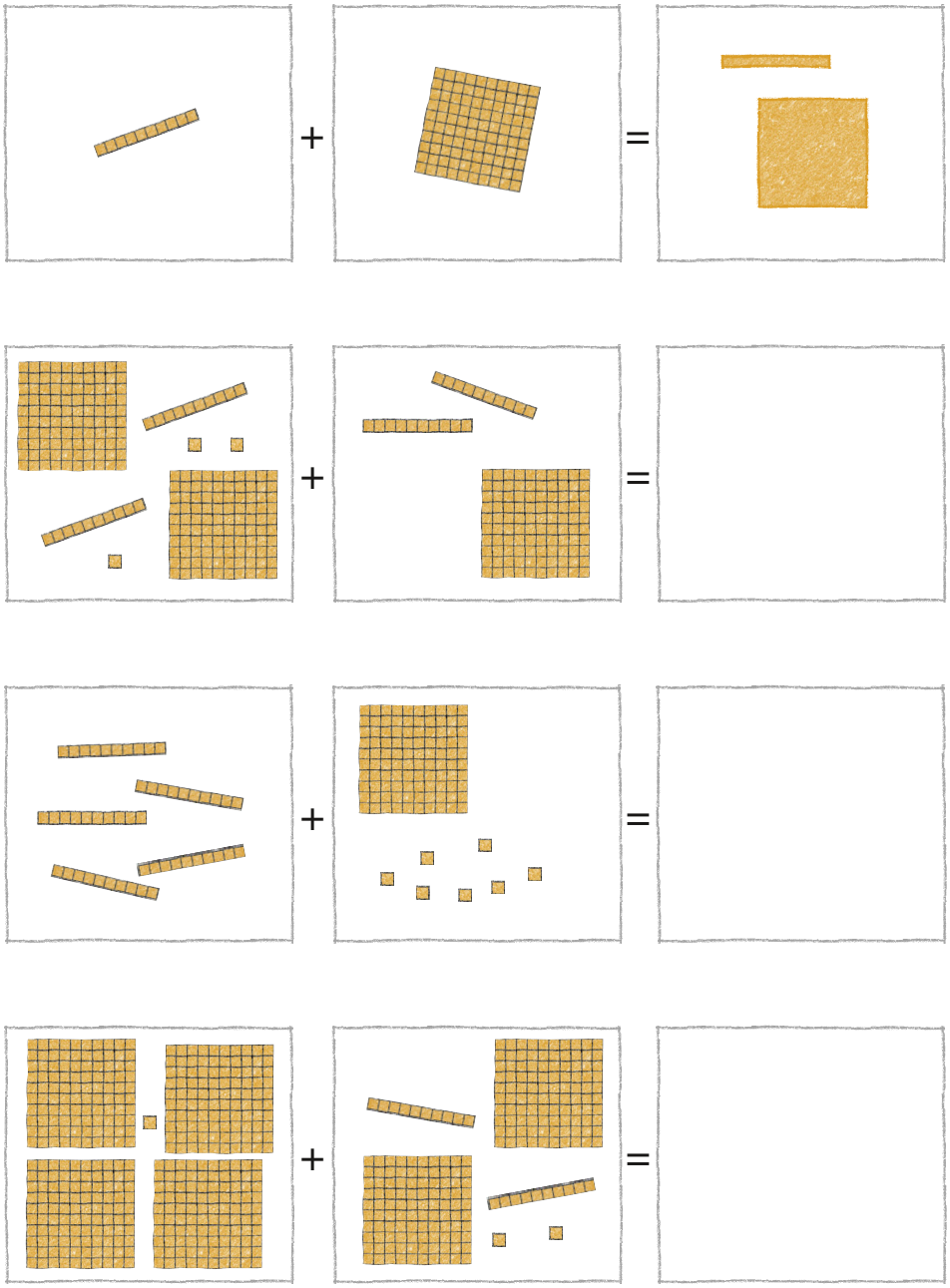

Rechne aus und zeichne die Lösung ein.

001-033_FH_3.indd 6 25.11.2011 11:07:36 Uhr